Name_____

Subtract. Use the ten frames for help.

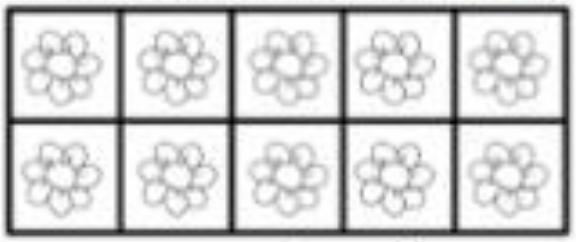

10−1= ☐

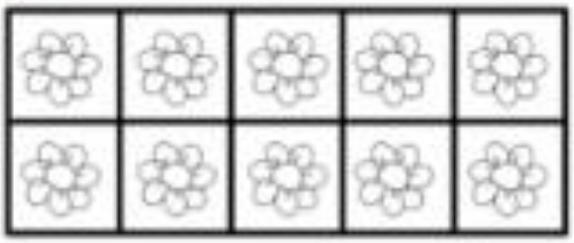

10−9= ☐

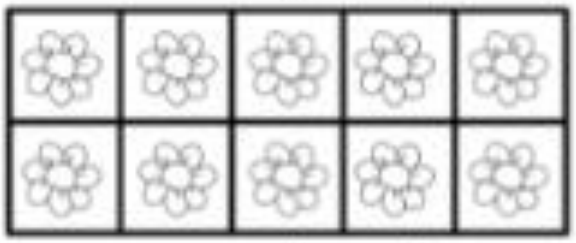

10−4= ☐

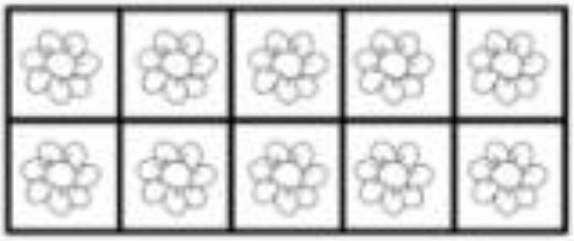

10−6= ☐

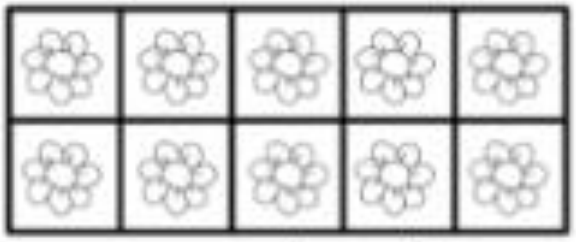

10−2= ☐

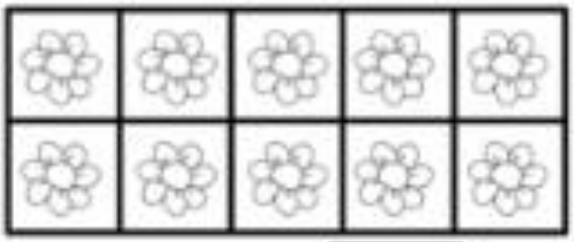

10−8= ☐

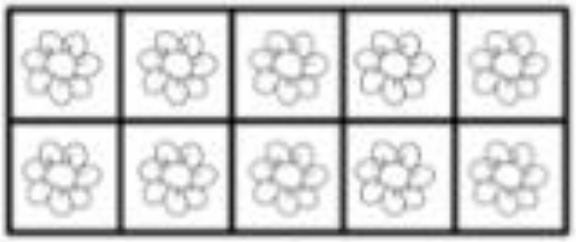

10−5= ☐

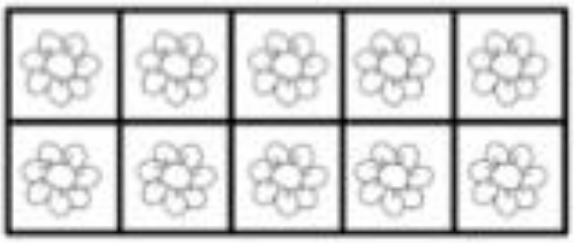

10−7= ☐

© Crazy About Learning